Worksheet 1 Generalization: Concepts and Symbols

Circle all the dogs.

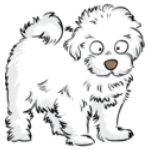
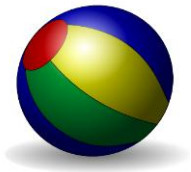
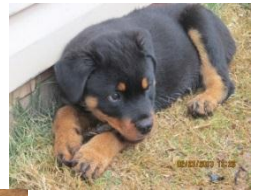
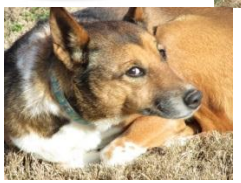
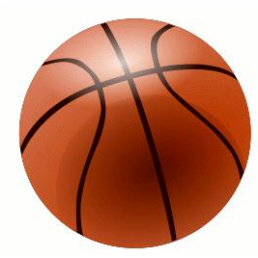
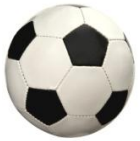
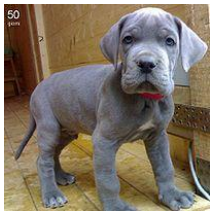
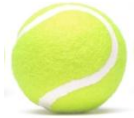

How many buses are there? _____

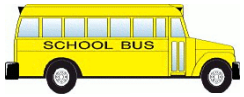

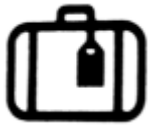
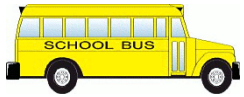

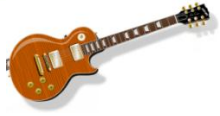
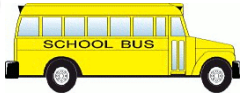

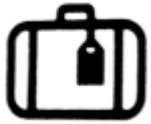
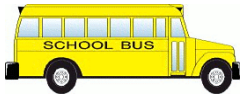

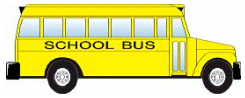

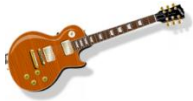

Fill in the table about the data below

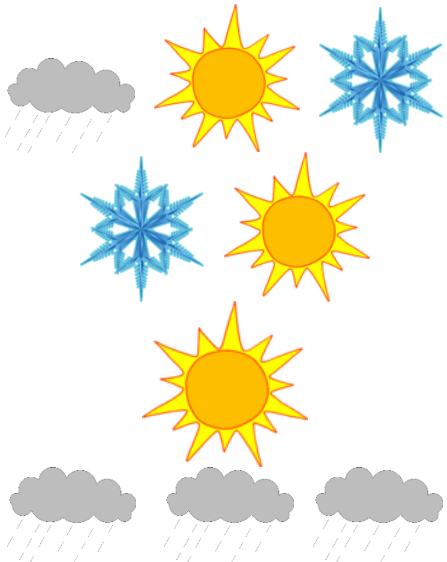

Weather	Number of Days
Sunny	3
Rainy	
Snowy	

How many pencils are there? _____

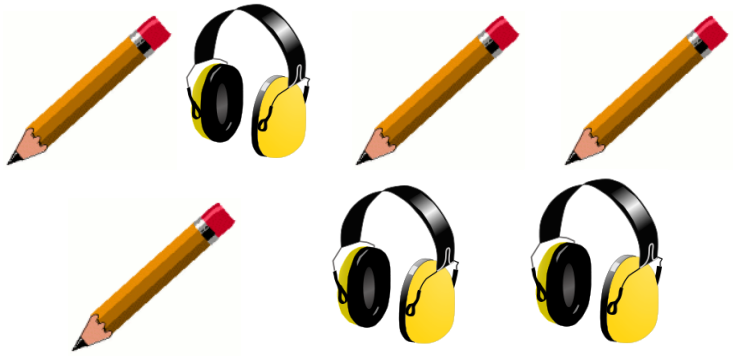

Which one shows the A on the y axis?

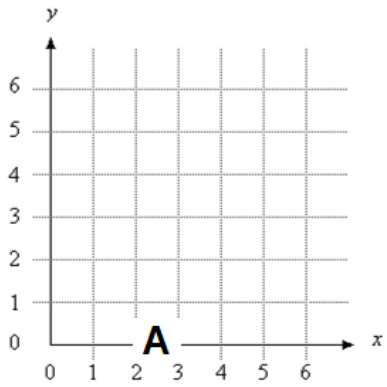

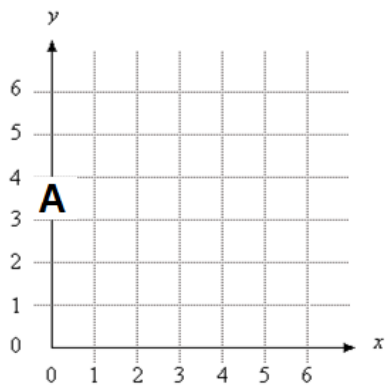

Which one shows the A on the x axis?

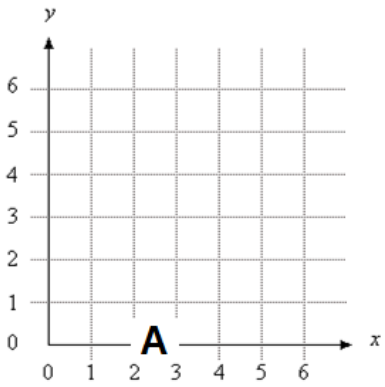

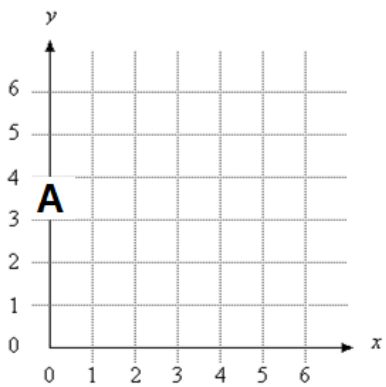

Draw a picture graph to represent the following data.

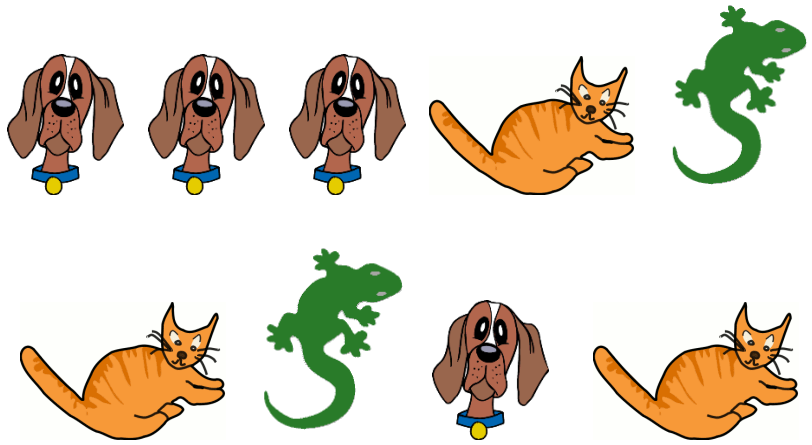

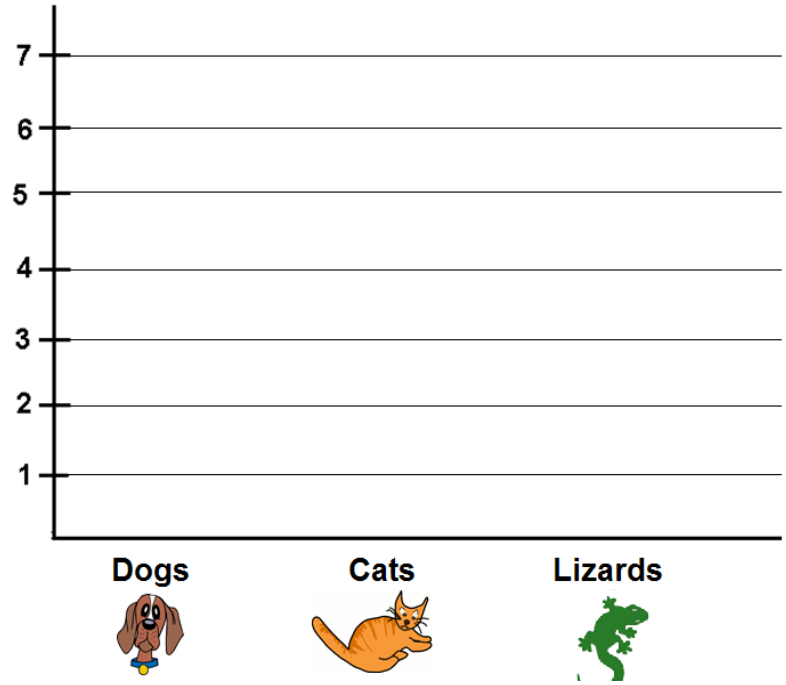