Find the volume of the following figures.

1)

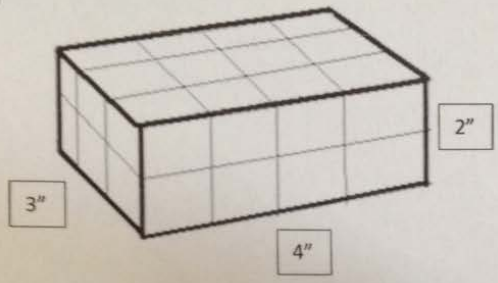

Volume = 24 in³

2)

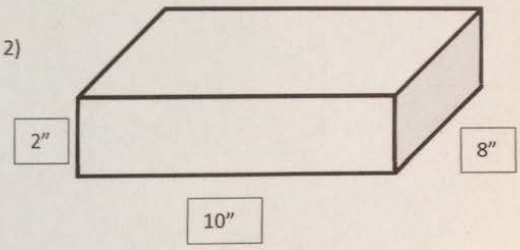

Volume = 160 in³

3)

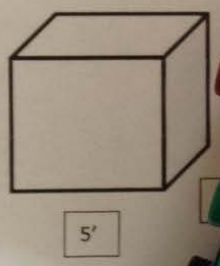

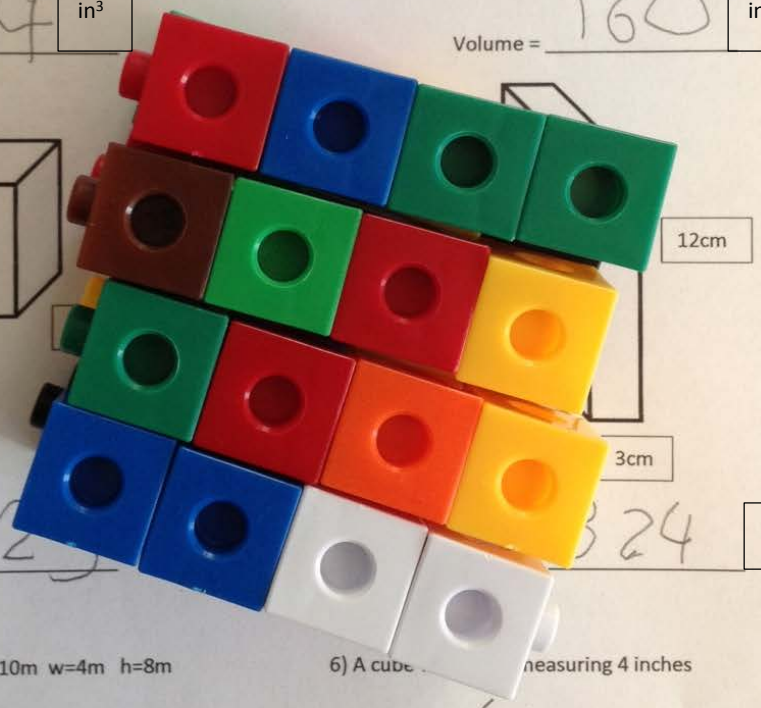

Volume = 129

324 cm³

5) A box measuring l=10m w=4m h=8m

Volume = 324 m³

6) A cube measuring 4 inches

Volume = 64 in³