Worksheet 2 Generalization: 3rd Grade Aligned Component

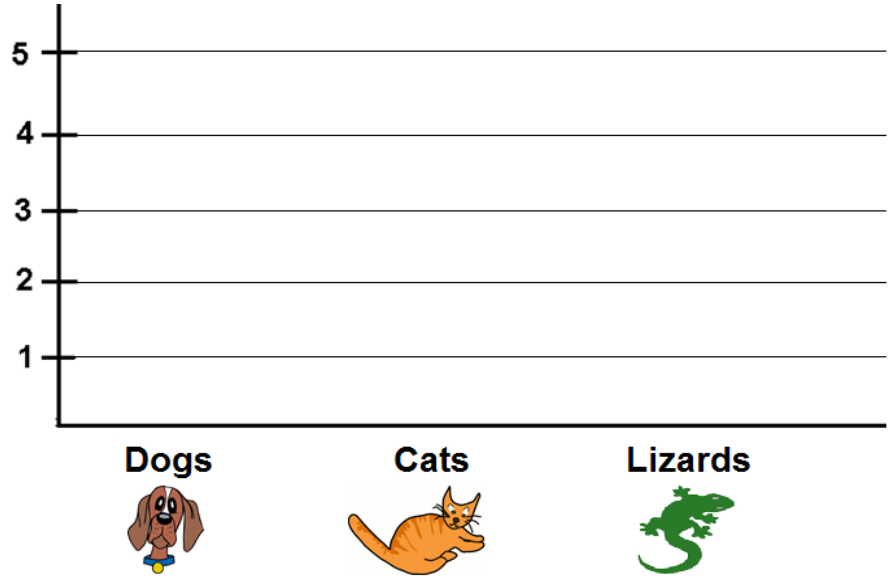

Draw a bar graph to represent the following data.

Pets	Number
Dogs	4
Cats	2
Lizards	3

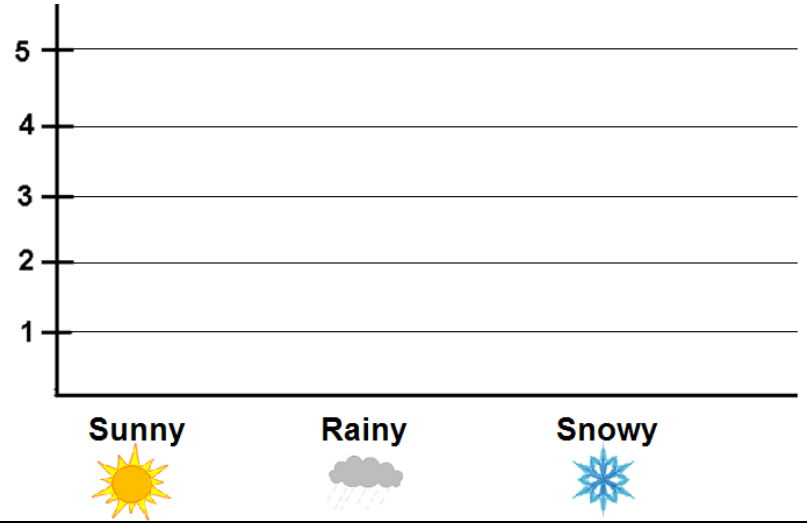

Draw a bar graph to represent the following data.

Weather	Number of Days
Sunny	3
Rainy	4
Snowy	1