Worksheet 1: Generalization (Concepts and Symbols)

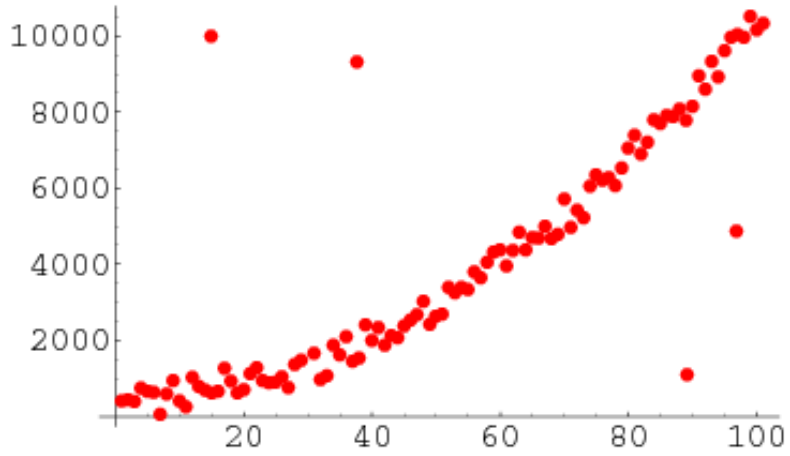

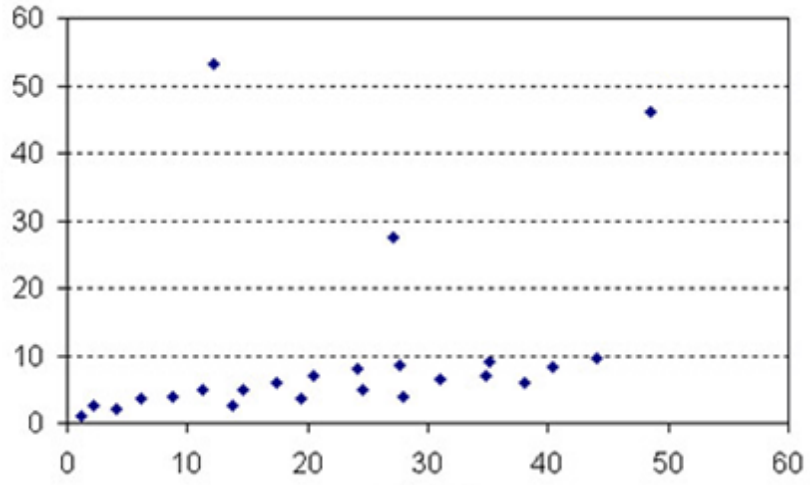

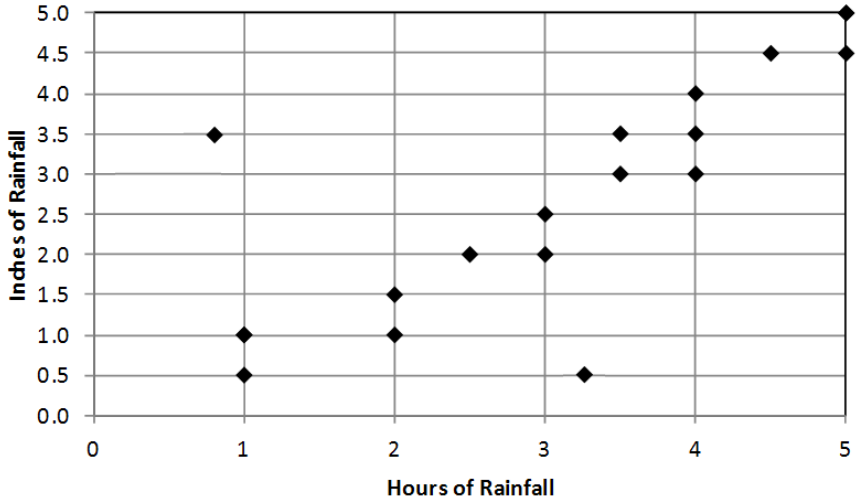

Circle all of the outliers on each of the scatterplots below:

Month	Total Rainfall (Inches)	Average High Temperature
March	1	65°
April	2	68°
May	1	75°
June	2	77°
July	2	80°
August	8	84°

How many total inches of rain fell in April? _____

What was the average high temperature in March? _____

How many total inches of rain fell in June? _____

What was the average high temperature in August? _____

How many total inches of rain fell in May? _____

What was the average high temperature in July? _____